تم تحميل هذا الملف من موقع المناهج الإماراتية

almanahj.com/ae

موقع المناهج الإماراتية

*للحصول على أوراق عمل لجميع الصفوف وجميع المواد اضغط هنا

https://almanahj.com/ae

* للحصول على أوراق عمل لجميع مواد الصف الثاني عشر المتقدم اضغط هنا

https://almanahj.com/ae/15

* للحصول على جميع أوراق الصف الثاني عشر المتقدم في مادة فيزياء ولجميع الفصول, اضغط هنا

https://almanahj.com/ae/15

* للحصول على أوراق عمل لجميع مواد الصف الثاني عشر المتقدم في مادة فيزياء الخاصة بـ اضغط هنا

https://almanahj.com/ae/15

* لتحميل كتب جميع المواد في جميع الفصول للـ الصف الثاني عشر المتقدم اضغط هنا

https://almanahj.com/ae/grade15

للتحدث إلى بوت المناهج على تلغرام: اضغط هنا

https://t.me/almanahj_bot

وزارة التربية والتعليم
قطاع العمليات المدرسية

UNITED ARAB EMIRATES
MINISTRY OF EDUCATION

الإمارات العربية المتحدة
وزارة التربية والتعليم

برنامج الدعم المدرسي
العام الدراسي 2019-2020

مركز أم الامارات

Final exam Review

Grade 12 Advanced / physics
Trimester 3 / Academic Year 2019-2020

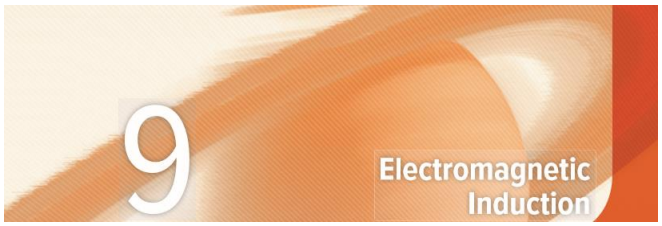

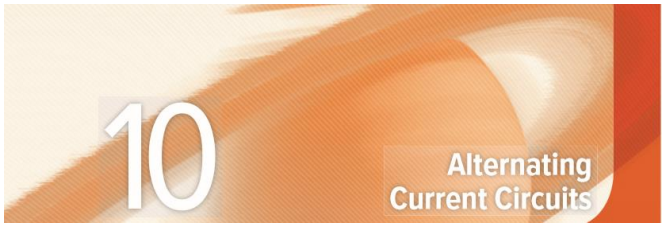

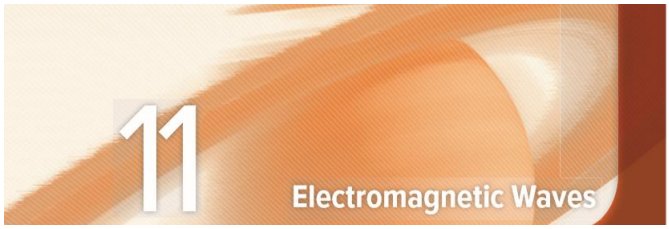

Prepared by Mohannad sami

Review

Chose the correct answer of the following questions.

1-

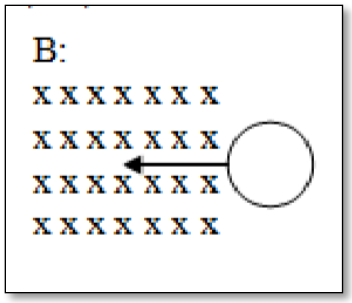

What is the direction of the induced current that produced in the loop shown in the figure, at the instant that the loop Enters the constant magnetic field B.

A. Clockwise.
B. Counterclockwise.
C. Out of the page.
D. No induced current will produce.

2-

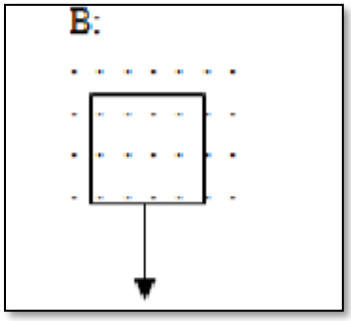

What is the direction of the induced current that produced in the rectangular loop shown in the figure, at the instant that the loop leaves the constant magnetic field B.

A. Clockwise.
B. Counterclockwise.
C. Out of the page plane.
D. Inside the page plane.

3-

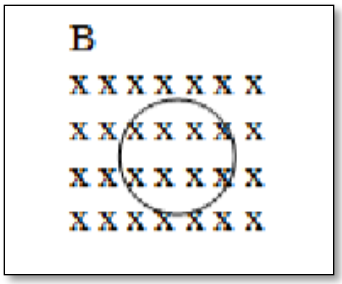

What is the direction of the induced magnetic field that produced in inside the loop shown in the figure, if the magnitude of the magnetic field B is increasing?

A. Inside the page plane.
B. Outside the page plane.
C. To the right of the page plane.
D. No induced magnetic field will produce.

4- What is the direction of the induced current produced in the loop shown in the figure?

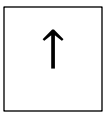
A

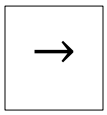
B

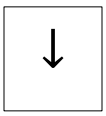
C

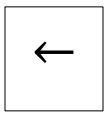
D

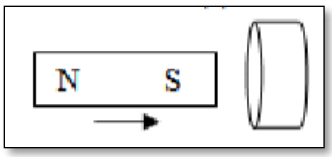

5-

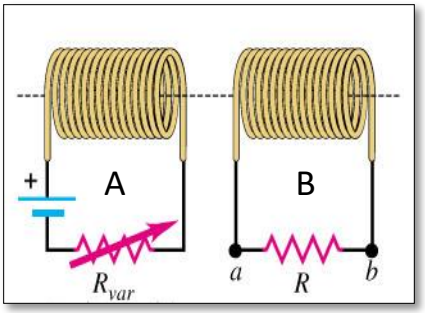

What is the direction of the induced current through the resistor R in circuit B, if the magnitude of the variable resistor in circuit A is decreased?

A. From a to b
B. From b to a
C. Oscillating between a and b
D. No induced current will produce.

6-

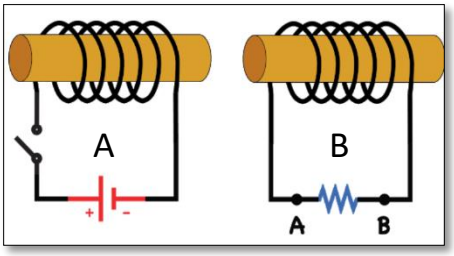

What is the direction of the induced current through the resistor in circuit B, at the instant of turning on circuit A.

A. From A to B
B. From B to A
C. Oscillating between A and B
D. No induced current will produce.

7-

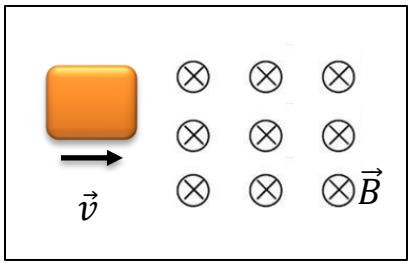

Determine the direction of the eddy currents that produced in the rectangular piece of metal shown in the figure, at the instant of entering the constant magnetic field B.

A. Inside the plane of page.
B. To the right of the plane of page
C. Counterclockwise
D. Clockwise

8- A magnetic field changing with time, $[B(t) = 6.2\ t^2]$ passing through a rectangular wire loop with (3 cm length and 2 cm width), if the angle between the magnetic field and the loop is 30 deg° what is the magnitude of the induced potential difference in that loop at t= 3 s?

A. 0.2 V
B. 1.3 V
C. 6.7 V
D. 0.01 V

9-

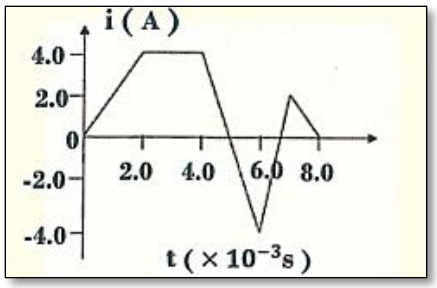

The graph represents the changes of the current during a different time interval in an inductor with inductance of 10 mH, what is the magnitude of the maximum induced potential difference in the inductor during the intervals shown in the graph?

A. 20 V
B. 40 V
C. 60 V
D. 80 V

10-

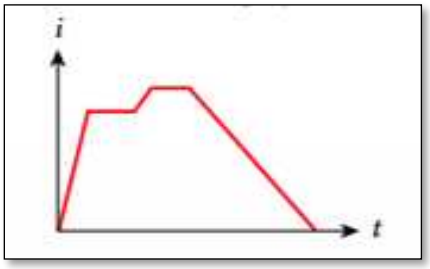

A graph of the current i through loop (A) as a function of time, t, is shown in the figure. Which graph best describes the induced potential difference as a function of time, in loop (B) located near loop A?

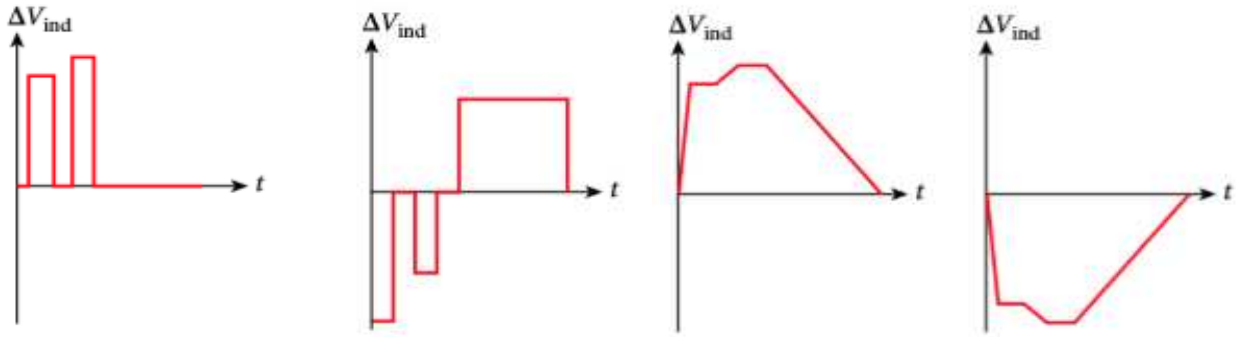

A B C D

11-

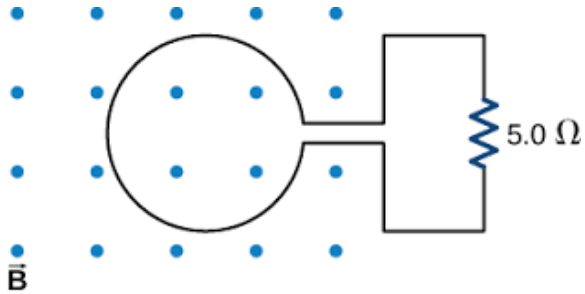

Find the magnitude of the induced current that flows through the resistor shown in the figure at t=3 s, if the magnetic field through the wire loop of 3.0 cm radius changing with time according to this equation $B = 2t^2 - 3$.

A. 1.7 mA
B. 2.9 mA
C. 6.8 mA
D. 9.1 mA

12-

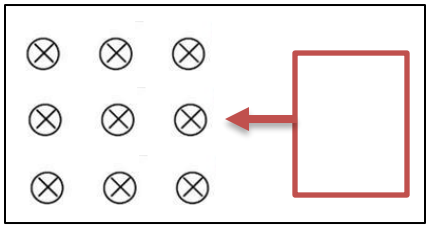

A rectangular loop of wire is pulled with a constant acceleration from a region of zero magnetic field into a region of a uniform magnetic field. During this process, the current induced in the loop.

A. will be some constant value that is not zero.
B. will increase linearly with time.
C. will increase exponentially with time.
D. will increase linearly with the square of the time

13-

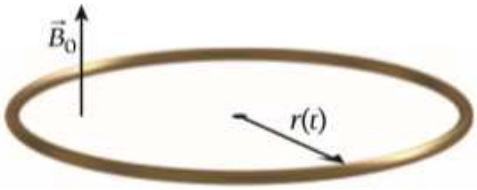

An elastic loop expands at a constant rate over time such that its radius is given by $r(t) = 0.1 + 0.015t$. A loop of 12.0 Ω resistance is placed in a uniform magnetic field B= 0.750 T, perpendicular to the plane of the loop. Calculate the magnitude of the induced current, at t = 5.00 s.

A. 4 mA
B. 3 mA
C. 2 mA
D. 1 mA

14- What is the inductance of solenoid with 50 cm length, 10 cm diameter and 700 turns?

A. 9.7 mH
B. 12.3 mH
C. 19.8 mH
D. 20.6 mH

15-

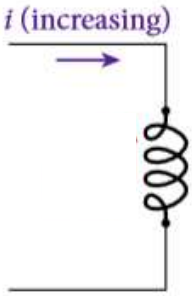

A current flow through a 9.7 mH solenoid, if the current magnitude changes from 12 A to 27 A in 125 ms through the solenoid. What is the magnitude of the induced emf in the solenoid?

A. 3.6 V
B. 2.9 V
C. 1.7 V
D. 1.2 V

16- A solenoid with a cross-sectional area of 5.0 cm^2 has 1000 turns and 35 cm length, a second coil wrapped around it and has 400 turns with the same length and area. The mutual inductance is:

A. 0.44 mH
B. 0.72 mH
C. 1.2 mH
D. 12 mH

17- Two coils of wire with 300 turns for the first one and 400 turns for the second one, are placed next to each other, the mutual inductance of each of them is 0.5 mH, if a constant current of 2.5 A flows through the first coil, what is the magnetic flux passes through the second coil?

A. 5.6×10^{-6} Wb
B. 4.9×10^{-6} Wb
C. 1.7×10^{-6} Wb
D. 3.1×10^{-6} Wb

18-

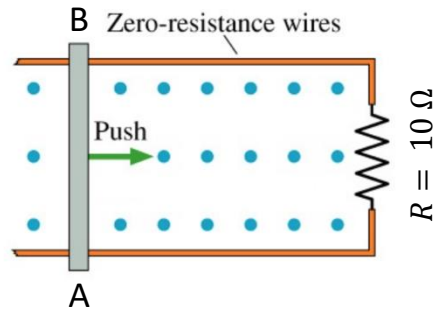

A conducting rod of length 10 cm slides to the right with constant speed of 5.6 m/s over two parallel metal bars placed in a magnetic field with a magnitude of 1.6 T, as shown in the figure. What is the induced current flows through the resistor R?

A. 0.09 A
B. 0.9 A
C. 1.8 A
D. 18 A

19- From the figure in the previous question, what is the polarity of each of points A, B when the wire moves through the magnetic field?

A. Point A positive, point B positive
B. Point A positive, point B negative
C. Point A negative, point B positive.
D. No polarity for point A, point B negative.

20-

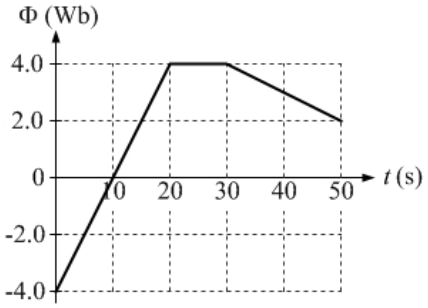

The graph shows the changing of magnetic flux with time. What is the induced potential difference in the loop during the first 20 seconds?

A. 0.4 V
B. 0.3 V
C. 0.2 V
D. 0.1 V

21-

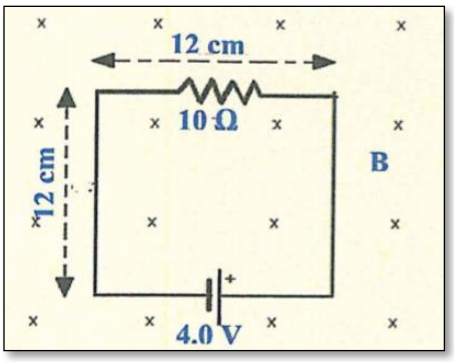

The magnetic field decreases through the circuit shown in the figure at a rate of 110 T/s, what is the current passes through the resistor during this changing in the magnetic field?

A. 0.24 A
B. 2.4 A
C. 1.6 A
D. 16 A

22-

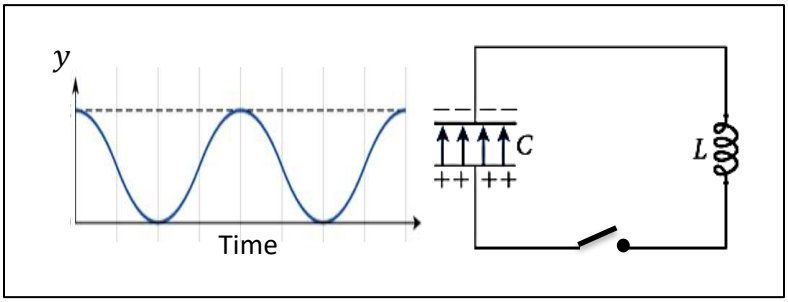

When we close the switch of the circuit shown in the figure, the electric current and the potential difference will oscillate through the circuit, which physical quantity represented by axis Y in the graph that related to the same circuit?

A. The charge between the capacitor plates.
B. The current intensity that passes through the circuit.
C. The energy stored in the electric field,
D. The energy stored in the magnetic field.

23- What is the magnetic energy stored in a coil with 0.3 mH inductance when 2.3 A DC current passes through it?

A. 1.5 J
B. 0.79 J
C. 3.6 J
D. Zero

24-

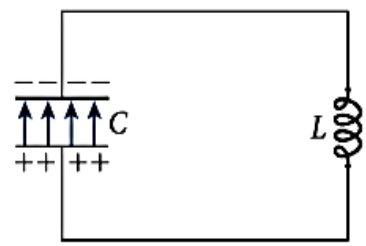

When does the current reache its maximum value In the LC circuit shown in the figure?

A. When the capacitor is fully charge.
B. When the capacitor is empty.
C. When the energy stored in the circuit is zero.
D. When the energy stored as a magnetic field is zero.

25-

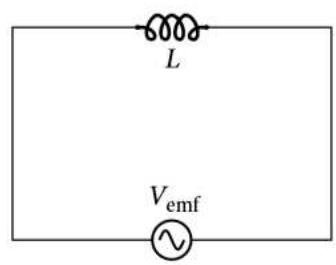

In the circuit with an inductor shown in the figure which of the following statements is correct about the phase difference between the current and the voltage?

A. The current lead the voltage with $\emptyset = \pi/2$
B. The current lags behind the voltage with $\emptyset = \pi/2$
C. The voltage lags behind the voltage with $\emptyset = \pi/2$
D. The voltage and the current are in phase.

26-

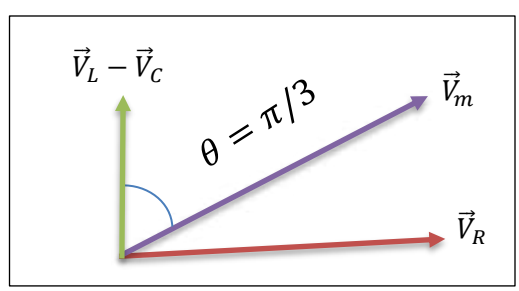

A series RLC circuit contains a 100.0 Ω resistor, a 0.50 H inductor, and a capacitor, the source of time-varying emf frequency is 420 rad/s, rely on the phasors of the voltage to find the capacitance.

A. 1.1×10^{-5} F
B. 3.4×10^{-5} F
C. 6.2×10^{-5} F
D. 5.9×10^{-5} F

27-

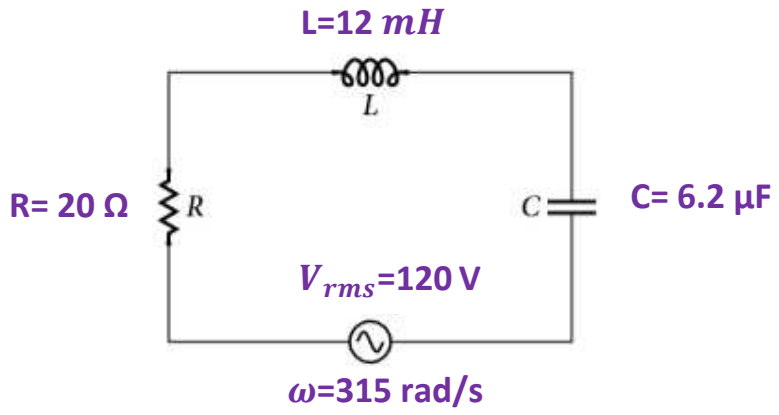

From the series RLC circuit shown in the figure find the following:

A. The inductive reactance.

……

B. The capacitive reactance.

……

C. The impedance

……

D. The phase constant

……

E. The current in the circuit

……

F. The voltage through the capacitor

……

G. The resonant frequency

……

28-

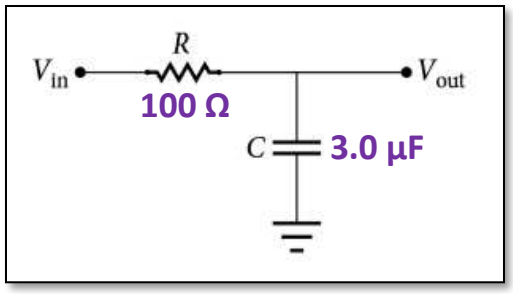

What is the break point frequency of the filter shown in the figure?

A. 58 Hz
B. 3.3 Hz
C. 1.2 Hz
D. 9.2 Hz

29- A circuit contains a source of time-varying emf, which is given by V_{emf} = 120.0 sin (377 t), and a capacitor with capacitance C = 5.00 μF. What is the current in the circuit at t = 1.00 s?

A. 0.750 A
B. 1.250 A
C. 0.226 A
D. 0.451 A

30- A time varying emf source, with a voltage given as function of time by $V = 200\sin(2\pi\, 60\, t)$, connected to a resistor of 20 Ω, what is the dissipated average power through the resistor?

A. 4000 W
B. 3000 W
C. 2000 W
D. 1000 W

31- The quality factor of the Am radio receiver circuit is 30, find the resonant frequency of the circuit?

A. 21 kHz
B. 38 kHz
C. 54 kHz
D. 66 kHz

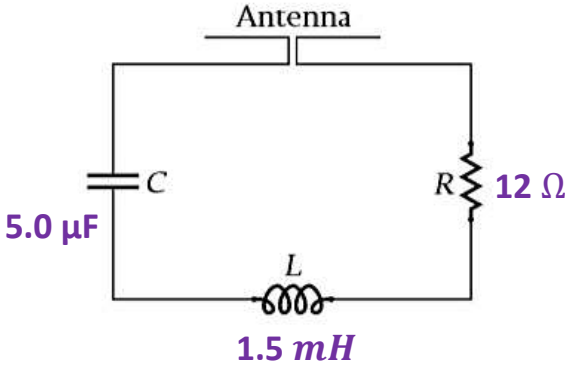

32- Which of the following EM waves is the fastest when it travels through the vacuum?

A. Radio waves.
B. Microwaves.
C. Ultraviolet waves.
D. All of them has the same speed.

33- Which of the following EM waves has the longest wavelength?

A. Visible light.
B. Gamma rays.
C. Ultraviolet rays.
D. Radio waves.

34-

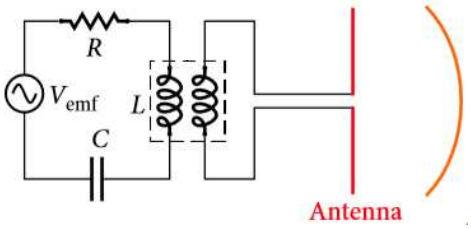

What is the inductance of the circuit shown in the figure if it produces an EM wave with frequency of 12 kHz? (C=12 μF)

A. 6.7×10^{-5} H
B. 3.4×10^{-5} H
C. 2.1×10^{-5} H
D. 1.5×10^{-5} H

35- A 3.00 kW carbon dioxide laser is used in laser welding. If the beam is 1.00 mm in diameter, what is the amplitude of the electric field in the beam.

A. 3.44×10^{6} V/m
B. 2.17×10^{6} V/m
C. 1.69×10^{6} V/m
D. 0.22×10^{6} V/m

The end